Concepts in Pictures 10

More than / Less than

PRESS Black Sheep

67, Middleton, Cowling, Keighley, W. Yorks. BD22 0DQ
Tel +44 (0)1535 631346, email: alan@blacksheeppress.co.uk

Licenced to Sure Start, Tower Hamlets PCT

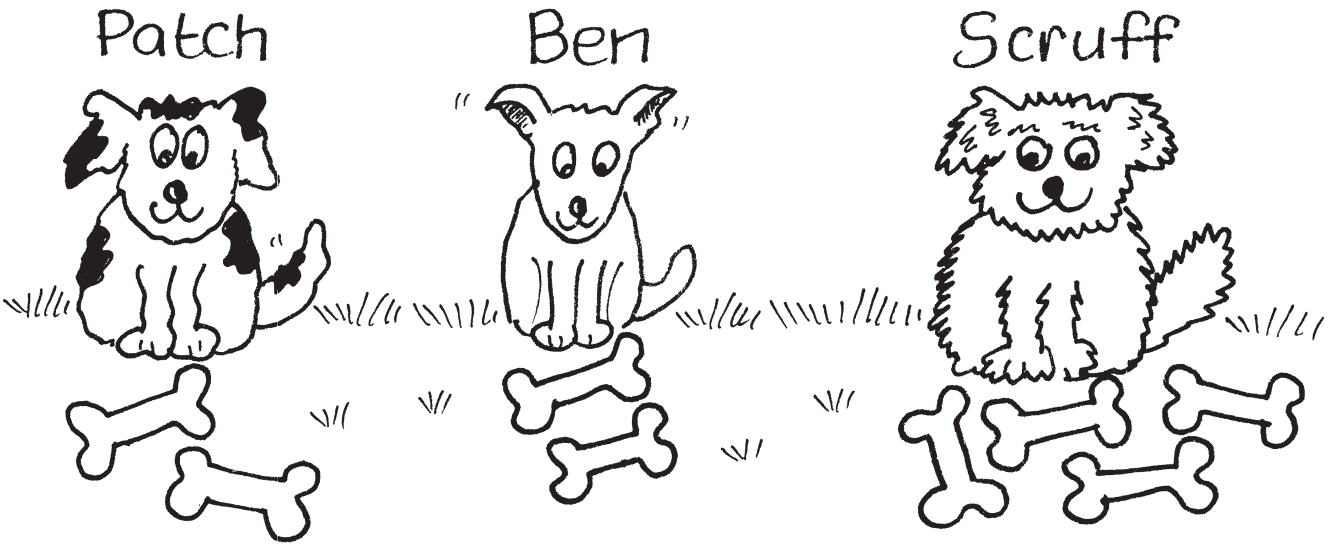

How many bones does Patch have?
How many bones does Ben have?
How many bones does Scruff have?
Scruff has MORE THAN the other dogs

. . . . . .

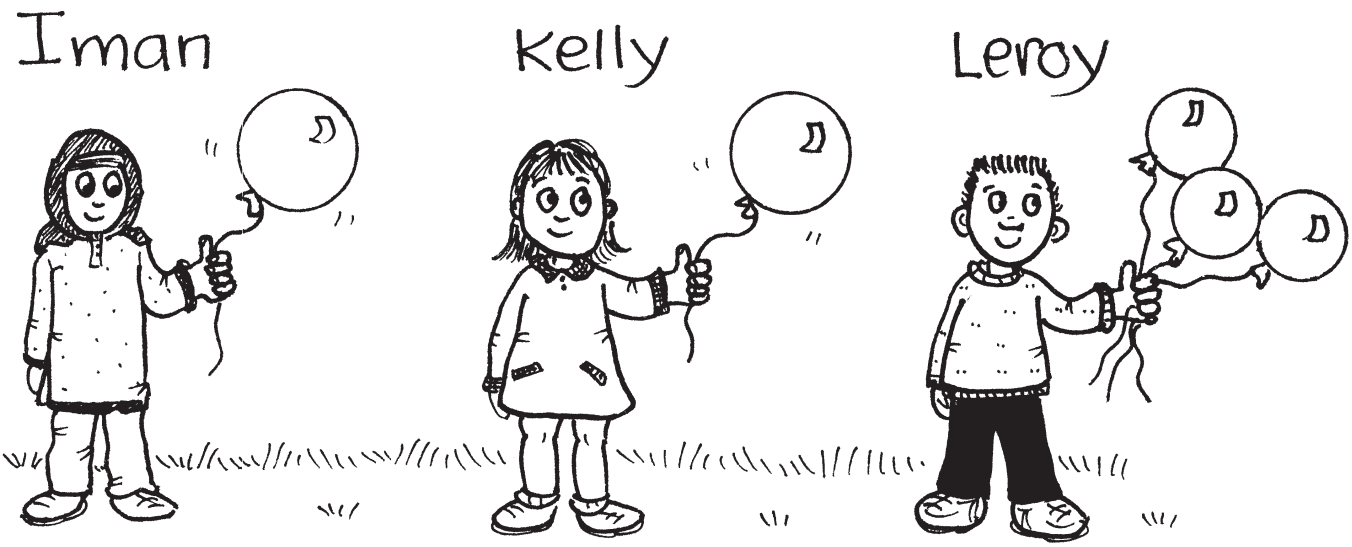

How many balloons does Iman have?
How many balloons does Kelly have?
How many balloons does Leroy have?
Leroy has MORE THAN the other children.

CIP10, More than/Less than © Helen Rippon, Black Sheep Press 2002. It is permitted for the licensee to photocopy this sheet for use in their clinic/school.

Black Sheep Press, 67, Middleton, Cowling, Keighley, W. Yorks, BD22 0DQ, England Tel; +44(0)1535 631346 Email; alan@blacksheep-epress.com Web; www.blacksheep-epress.com

Licenced to Sure Start, Tower Hamlets PCT

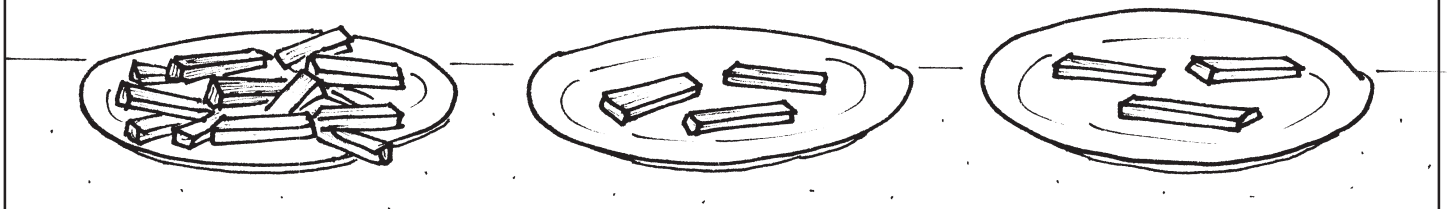

Tick the plate that has more chips on it than the others

Tell me about the plate you ticked.

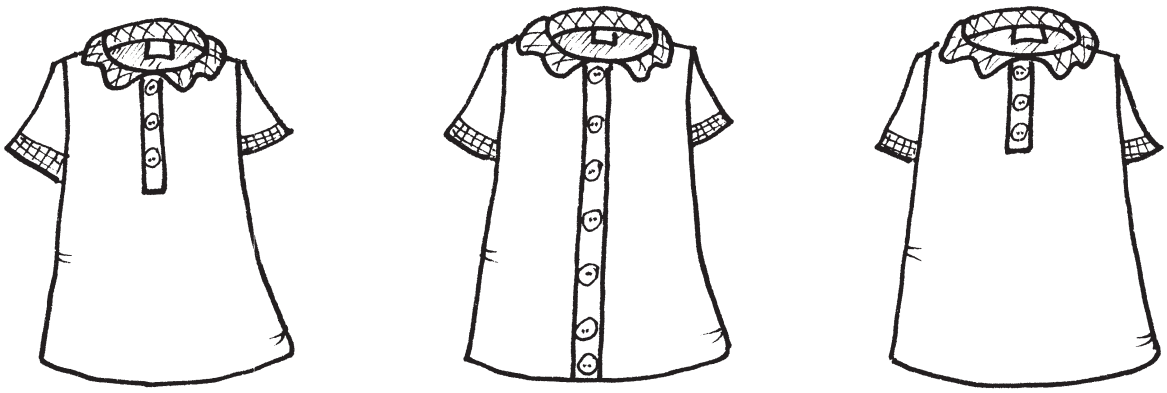

Which dress has more buttons than the others? Colour it in.

Tell me about the dress you coloured in.

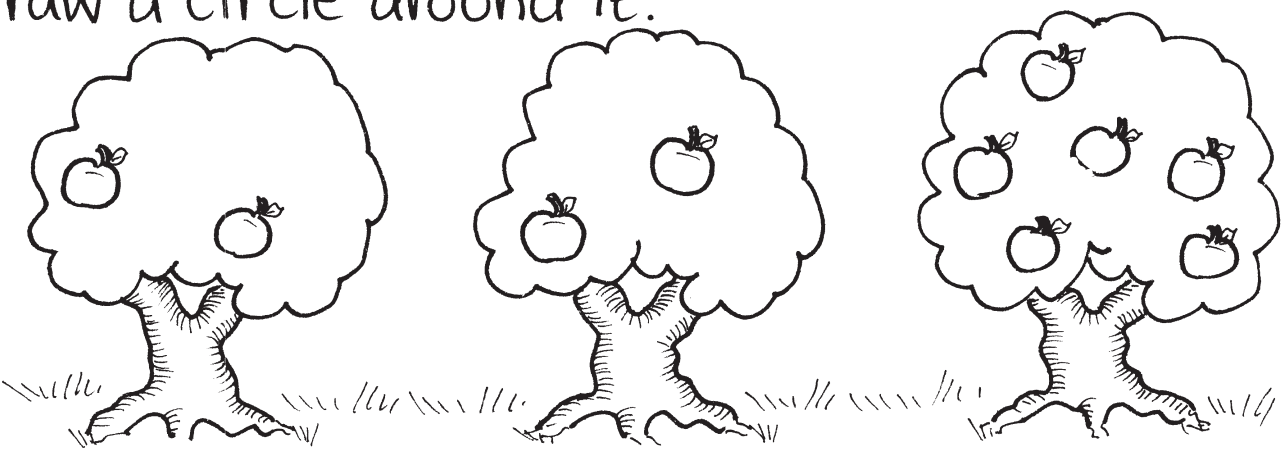

Which tree has more apples than the others? Draw a circle around it.

Tell me about the tree you circled.

CIP10, More than/Less than © Helen Rippon, Black Sheep Press 2002. It is permitted for the licensee to photocopy this sheet for use in their clinic/school.
Black Sheep Press, 67, Middleton, Cowling, Keighley, W. Yorks, BD22 0DQ, England Tel; +44(0)1535 631346 Email; alan@blacksheep-epress.com Web; www.blacksheep-epress.com

Licenced to Sure Start, Tower Hamlets PCT

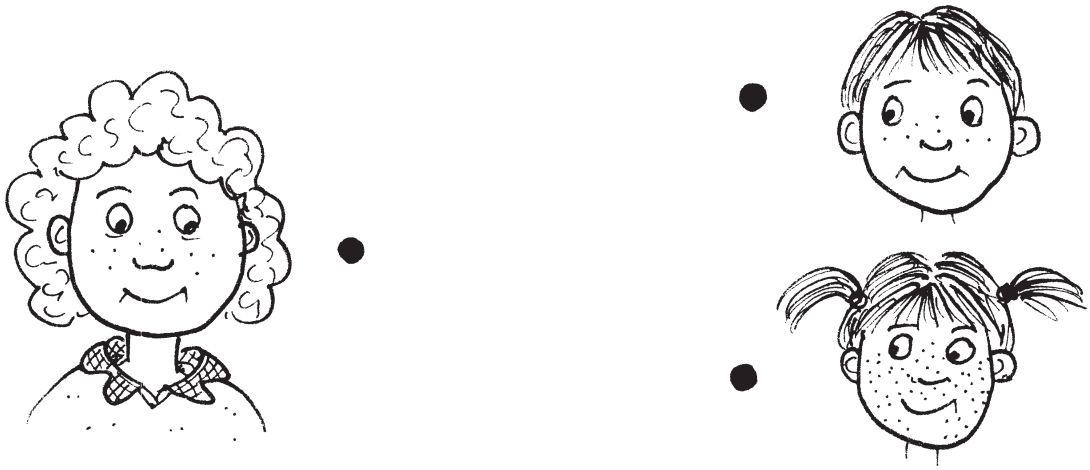

Jenny has freckles on her face. Draw a line to the person who has more freckles than Jenny.

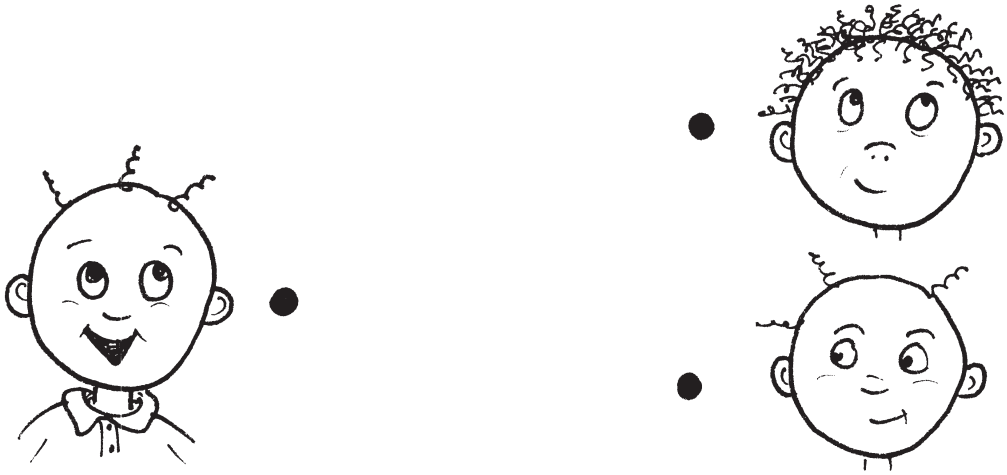

Baby Ben has some hairs on his head. Draw a line to the baby who has more hair than Ben

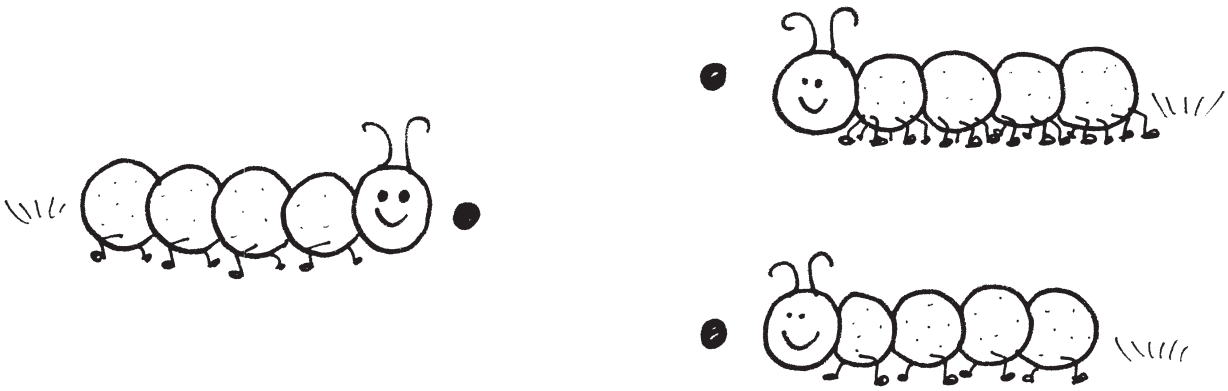

Katy Caterpillar has lots of legs. Draw a line to the caterpillar with more legs than Katy.

CIP10, More than/Less than © Helen Rippon, Black Sheep Press 2002. It is permitted for the licensee to photocopy this sheet for use in their clinic/school.

Black Sheep Press, 67, Middleton, Cowling, Keighley, W. Yorks, BD22 0DQ, England Tel; +44(0)1535 631346 Email; alan@blacksheep-epress.com Web; www.blacksheep-epress.com

Licenced to Sure Start, Tower Hamlets PCT

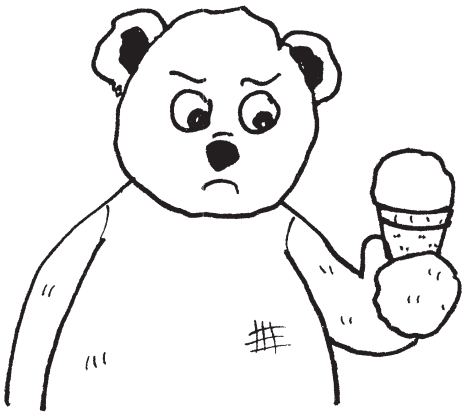

Big Ted is a greedy bear. He always wants more food than anyone else.

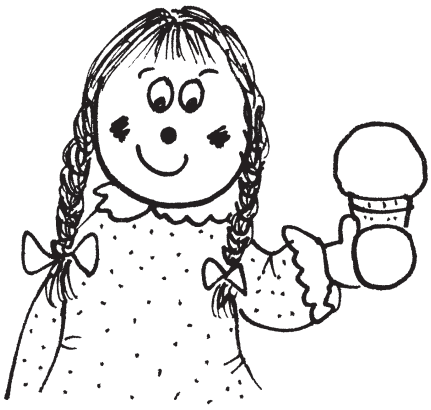

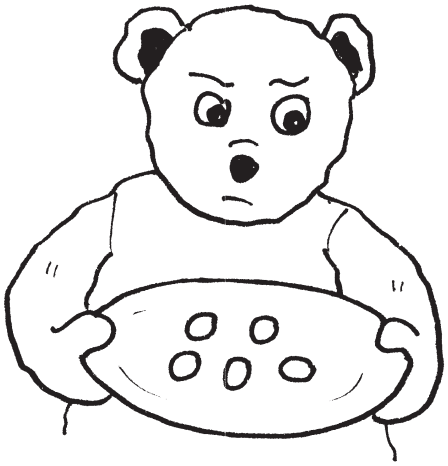

Big Ted and Rag Doll have ice-creams.
Big Ted says, "I want MORE than her!"
What did Big Ted say?
Draw MORE ice-cream on Big Ted's cornet.
Do they have the same amount of ice-cream now?

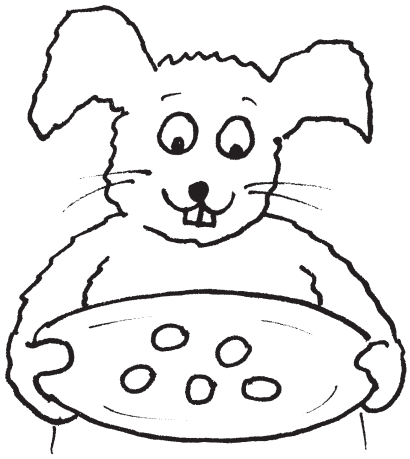

Big Ted and Rabbit have beans for tea.
Big Ted says, "I want MORE than him!"
What did Big Ted say?
Draw more beans on Big Ted's plate.
Do they have the same amount of beans now?

CIP10, More than/Less than © Helen Rippon, Black Sheep Press 2002. It is permitted for the licensee to photocopy this sheet for use in their clinic/school.

Black Sheep Press, 67, Middleton, Cowling, Keighley, W. Yorks, BD22 0DQ, England Tel; +44(0)1535 631346 Email; alan@blacksheep-epress.com Web; www.blacksheep-epress.com

Licenced to Sure Start, Tower Hamlets PCT

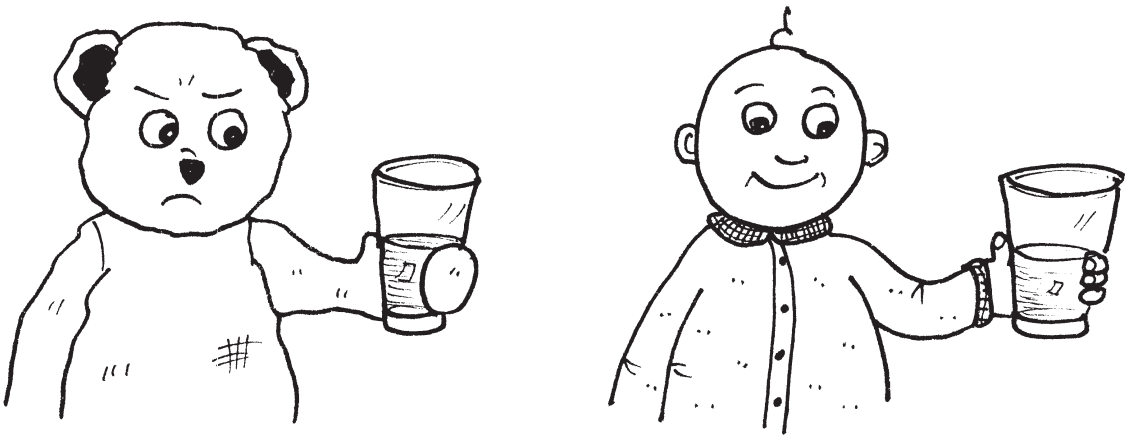

Big Ted and Baby have drinks of juice.
Big Ted says, " I want MORE than him!"
What did Big Ted say?
Draw more juice in Big Teds glass.
Do they have the same amount of juice now?

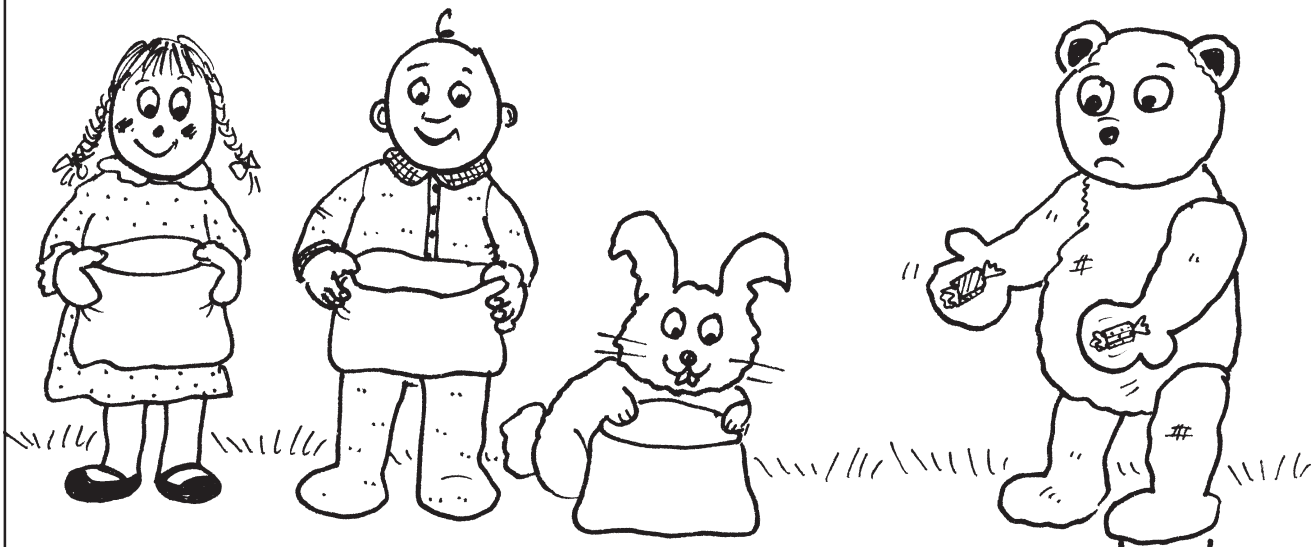

mum gave everyone some sweets... but only gave two sweets to the greedy bear.
Draw lots of sweets in Rag Doll's bag, Baby's bag, and Rabbit's bag.
Big Ted says, "They've got MORE than me!"
What did Big Ted say? Is he right?

CIP10, More than/Less than © Helen Rippon, Black Sheep Press 2002. It is permitted for the licensee to photocopy this sheet for use in their clinic/school.
Black Sheep Press, 67, Middleton, Cowling, Keighley, W. Yorks, BD22 0DQ, England Tel; +44(0)1535 631346 Email; alan@blacksheep-epress.com Web; www.blacksheep-epress.com

Licenced to Sure Start, Tower Hamlets PCT

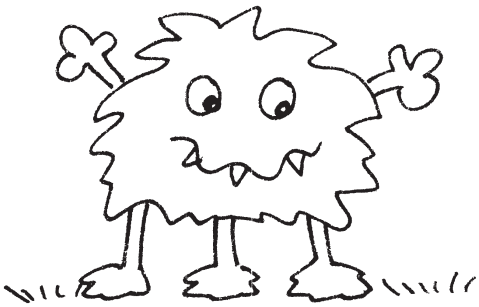

This monster has three legs.

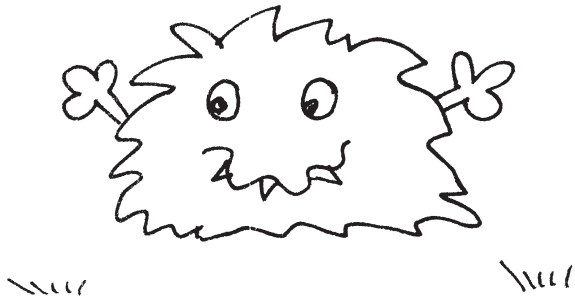

Draw more than three legs on this monster.

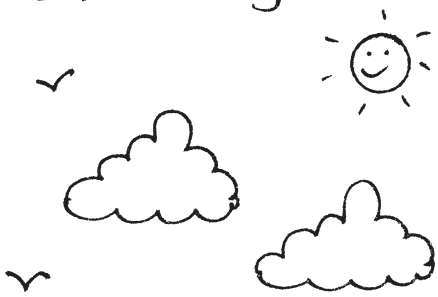

There are two clouds in the sky.

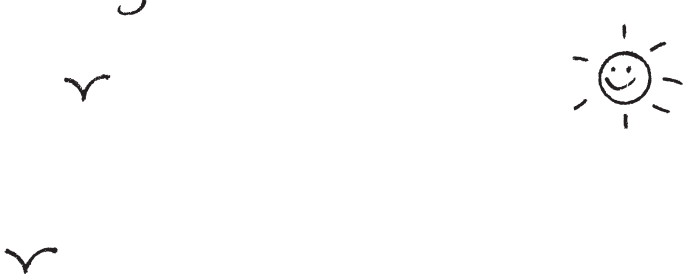

Draw more than two clouds in this sky.

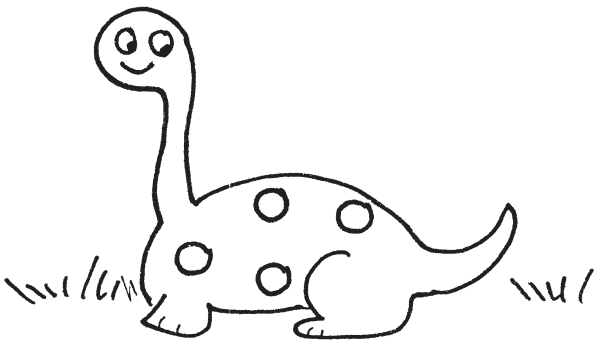

This dinosaur has four spots on it.

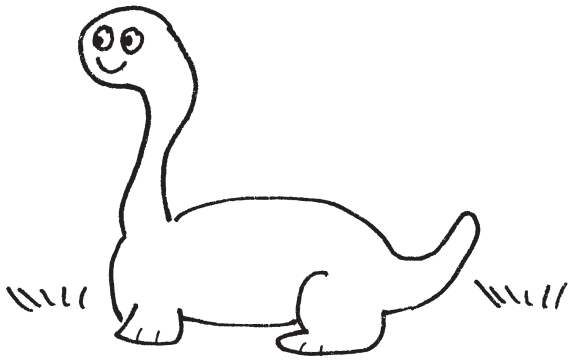

Draw more than four spots on this dinosaur.

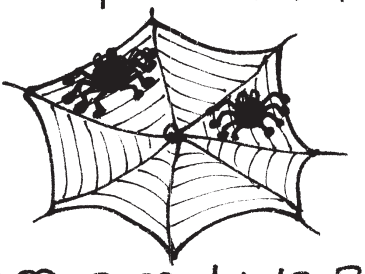

There are two spiders on this web.

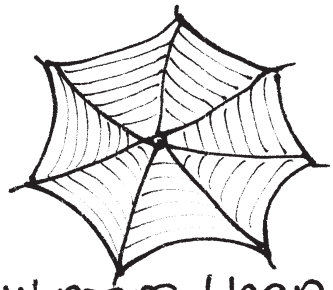

Draw more than two spiders on this web.

CIP10, More than/Less than © Helen Rippon, Black Sheep Press 2002. It is permitted for the licensee to photocopy this sheet for use in their clinic/school.

Black Sheep Press, 67, Middleton, Cowling, Keighley, W. Yorks, BD22 0DQ, England Tel; +44(0)1535 631346 Email; alan@blacksheep-epress.com Web; www.blacksheep-epress.com

Licenced to Sure Start, Tower Hamlets PCT

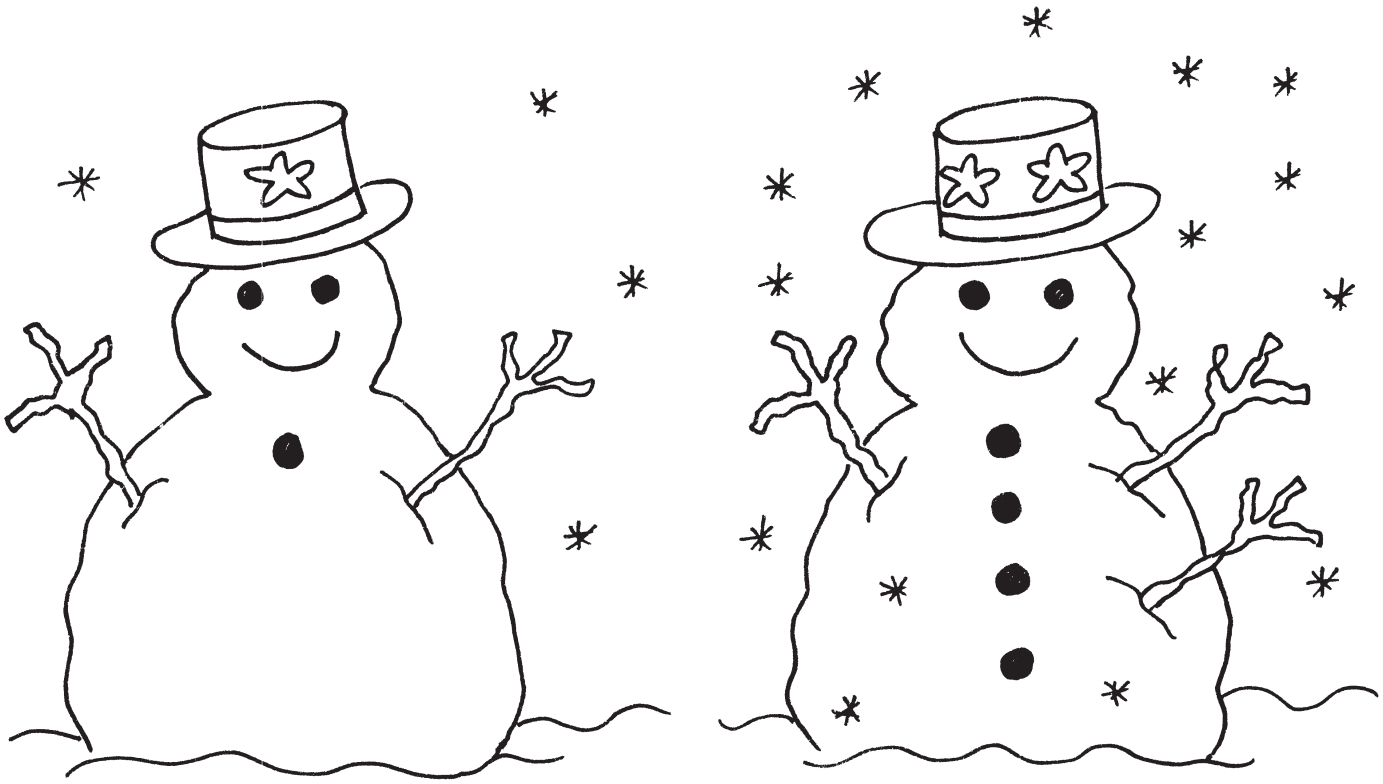

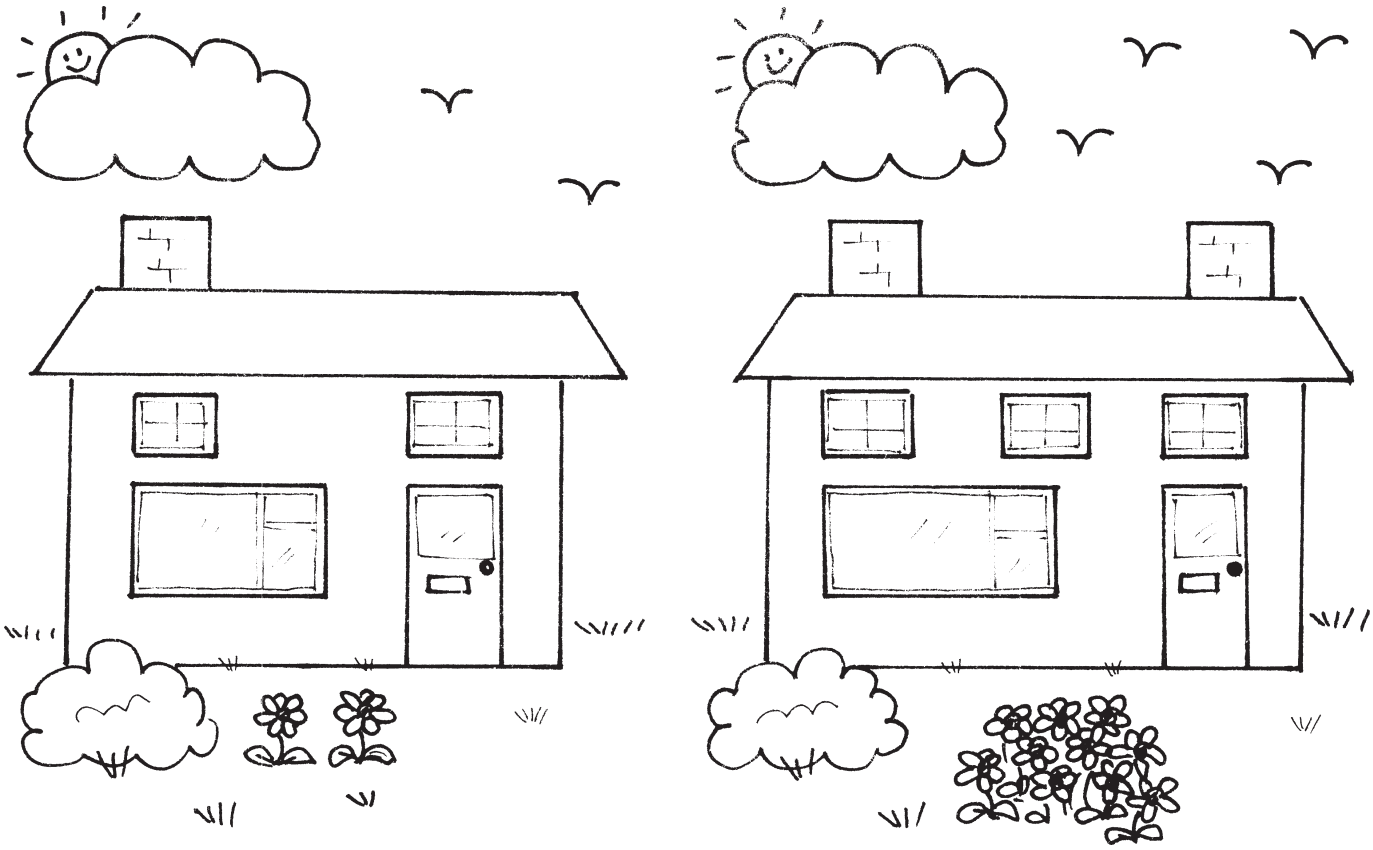

Using the words ... MORE THAN .... spot 4 things that are different on each pair of pictures.

CIP10, More than/Less than © Helen Rippon, Black Sheep Press 2002. It is permitted for the licensee to photocopy this sheet for use in their clinic/school.

Black Sheep Press, 67, Middleton, Cowling, Keighley, W. Yorks, BD22 0DQ, England Tel; +44(0)1535 631346 Email; alan@blacksheep-epress.com Web; www.blacksheep-epress.com

Licenced to Sure Start, Tower Hamlets PCT

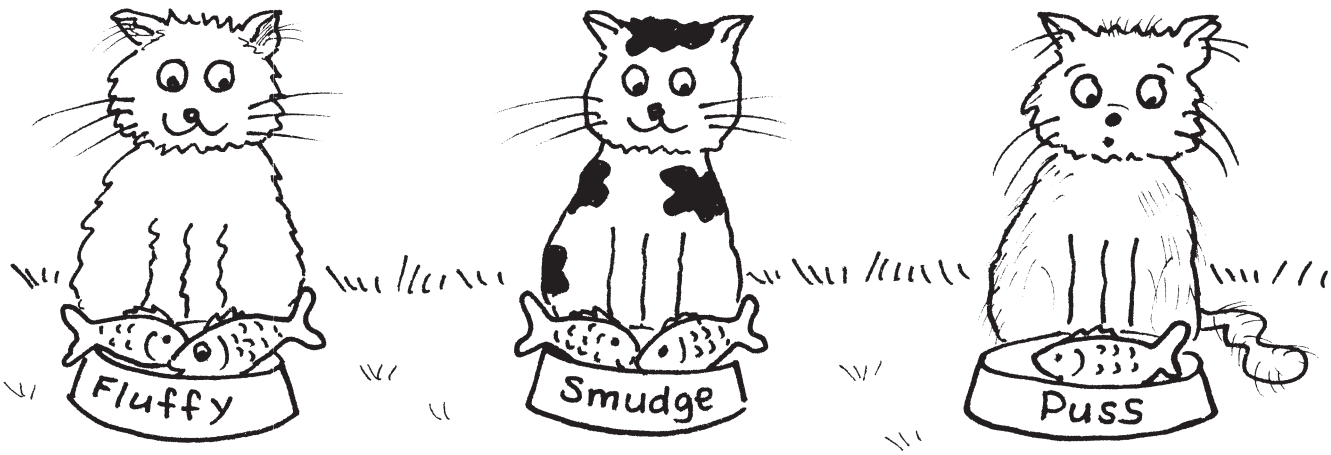

How many fish does Fluffy have?
How many fish does Smudge have?
How many fish does Puss have?
Puss has LESS THAN the other cats

Vikram Emily Danny

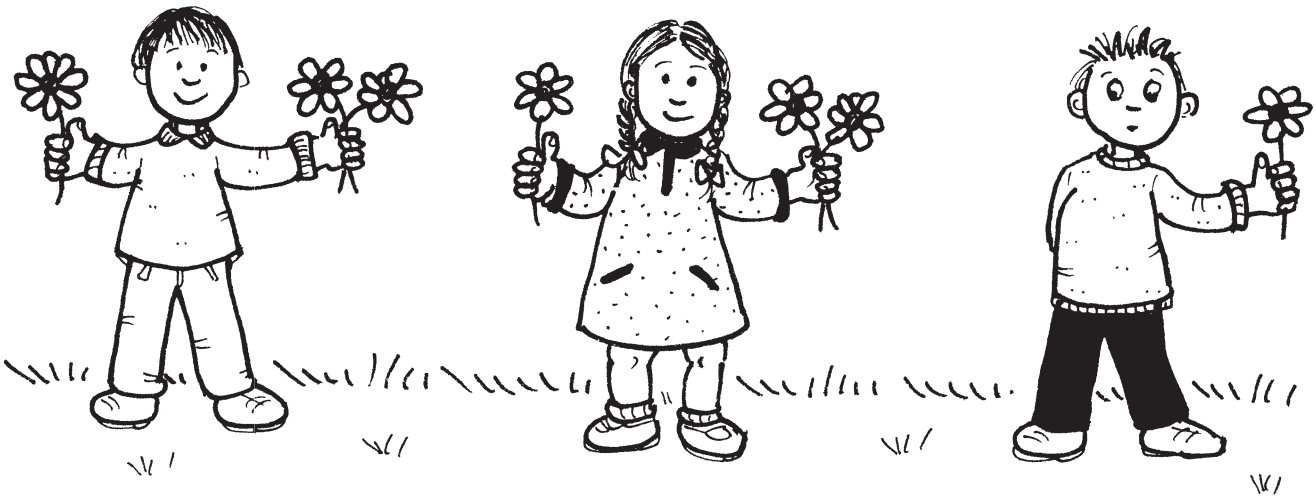

How many flowers does Vikram have?
How many flowers does Emily have?
How many flowers does Danny have?
Danny has LESS THAN the other children

CIP10, More than/Less than © Helen Rippon, Black Sheep Press 2002. It is permitted for the licensee to photocopy this sheet for use in their clinic/school.
Black Sheep Press, 67, Middleton, Cowling, Keighley, W. Yorks, BD22 0DQ, England Tel; +44(0)1535 631346 Email; alan@blacksheep-epress.com Web; www.blacksheep-epress.com

Licenced to Sure Start, Tower Hamlets PCT

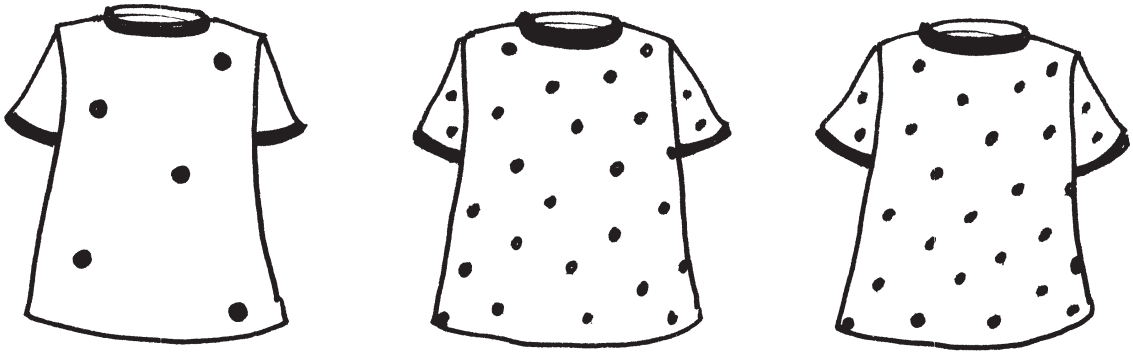

Colour in the shirt that has less spots than the others.

Tell me about the T-shirt you coloured in.

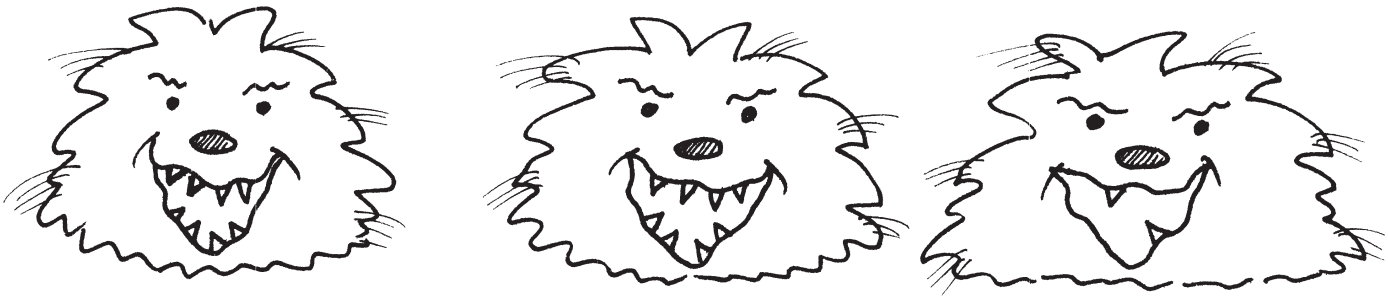

Draw a circle around the monster who has less teeth than the others.

Tell me about the monster you drew around.

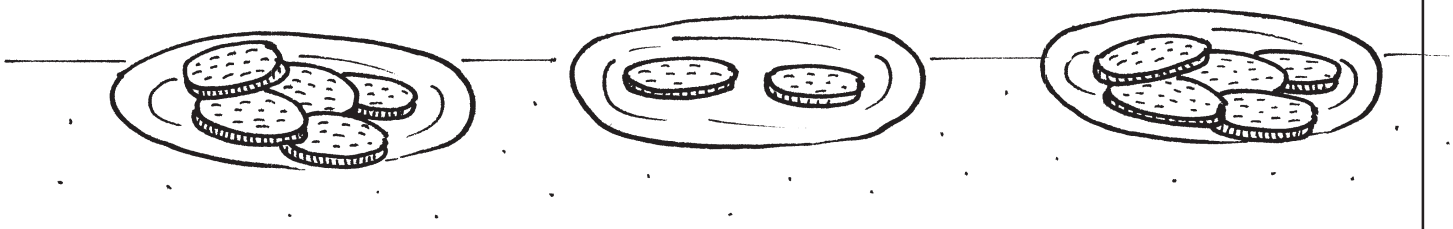

Tick the plate that has less biscuits on it than the others

Tell me about the plate you ticked.

CIP10, More than/Less than © Helen Rippon, Black Sheep Press 2002. It is permitted for the licensee to photocopy this sheet for use in their clinic/school.

Black Sheep Press, 67, Middleton, Cowling, Keighley, W. Yorks, BD22 0DQ, England Tel; +44(0)1535 631346 Email; alan@blacksheep-epress.com Web; www.blacksheep-epress.com

Licenced to Sure Start, Tower Hamlets PCT

Micky Monster HATES vegetables...but his mum makes him eat some at every meal.

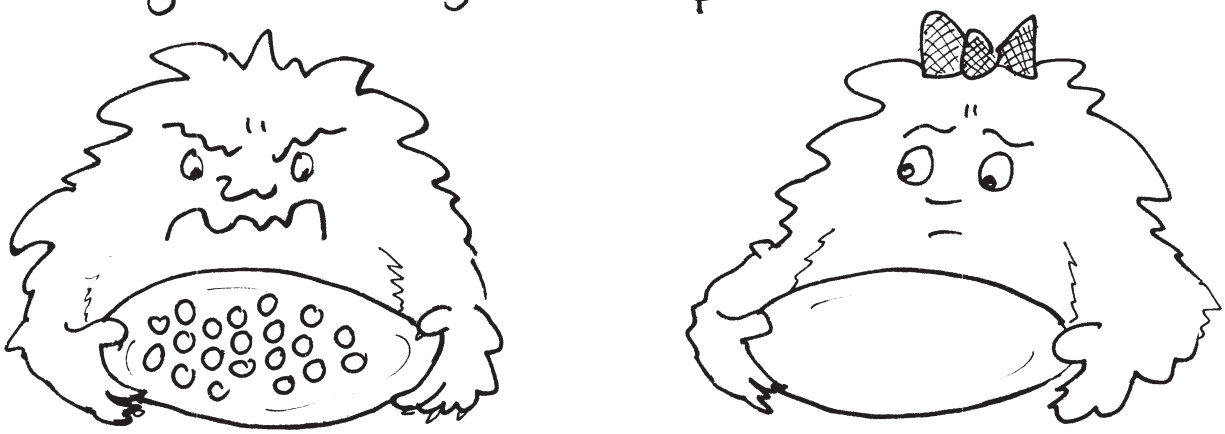

Mum gave Micky some peas.

Micky says, "I want LESS than this!"
What did Micky say?
Draw less peas on Mum's plate.
Is there the same number of peas on each plate?

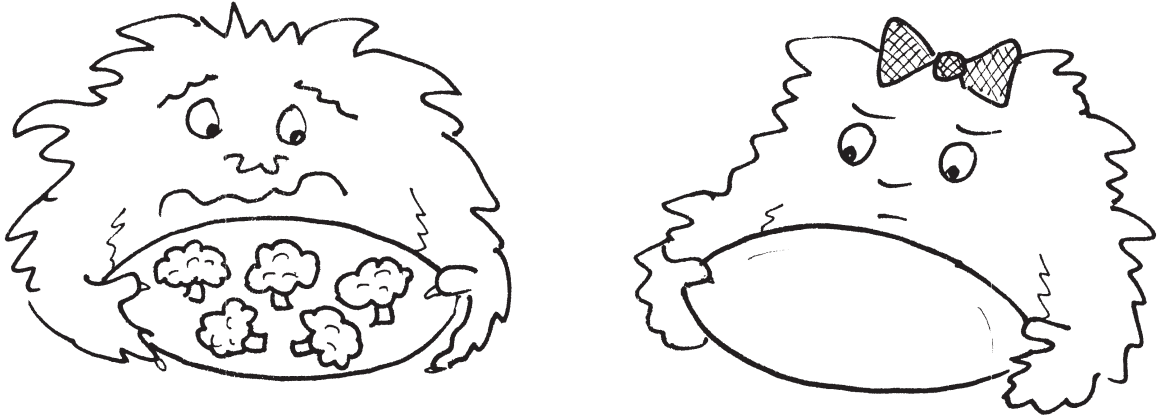

Mum gave Micky some cauliflower

Micky says "I want LESS than this!"
What did Micky say?
Draw less cauliflower on Mum's plate.
Is there the same amount on each plate?

CIP10, More than/Less than © Helen Rippon, Black Sheep Press 2002. It is permitted for the licensee to photocopy this sheet for use in their clinic/school.
Black Sheep Press, 67, Middleton, Cowling, Keighley, W. Yorks, BD22 0DQ, England Tel; +44(0)1535 631346 Email; alan@blacksheep-epress.com Web; www.blacksheep-epress.com

Licenced to Sure Start, Tower Hamlets PCT

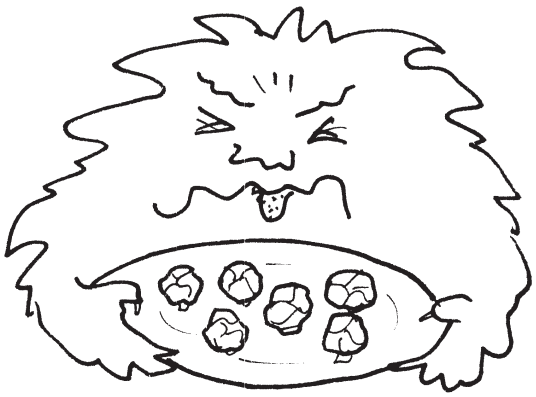

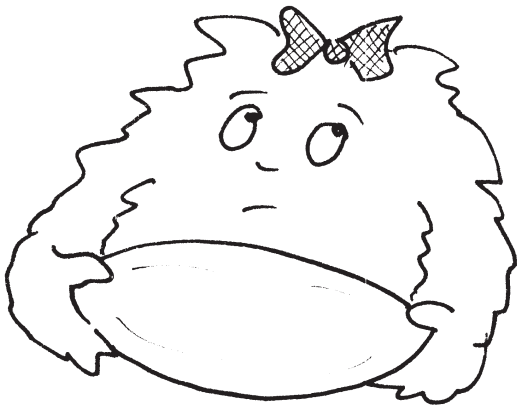

Mum gave Micky some Brussel Sprouts.

Micky says "I want LESS than this!"
What did Micky say?
Draw less sprouts on Mum's plate.
Is there the same number of sprouts on each plate?

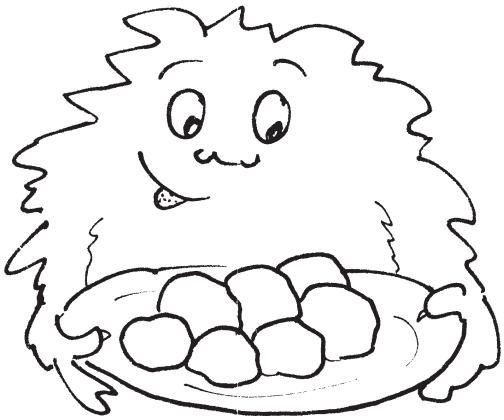

Micky got himself a dish of ice-cream.

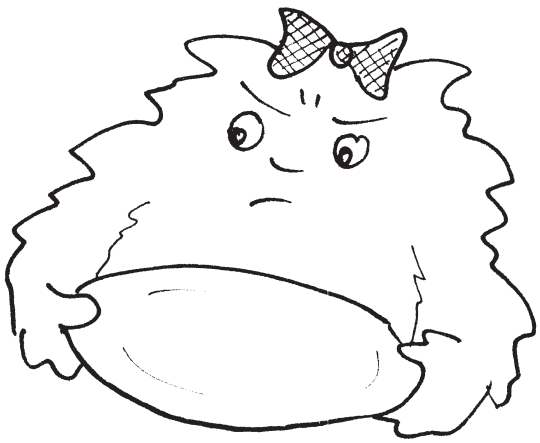

Mum said, "Eat less than that!"
What did Mum say?
Draw less ice-cream on Mum's plate.
Is there the same amount of ice-cream on each plate?

CIP10, More than/Less than © Helen Rippon, Black Sheep Press 2002. It is permitted for the licensee to photocopy this sheet for use in their clinic/school.
Black Sheep Press, 67, Middleton, Cowling, Keighley, W. Yorks, BD22 0DQ, England Tel; +44(0)1535 631346 Email; alan@blacksheep-epress.com Web; www.blacksheep-epress.com

Licenced to Sure Start, Tower Hamlets PCT

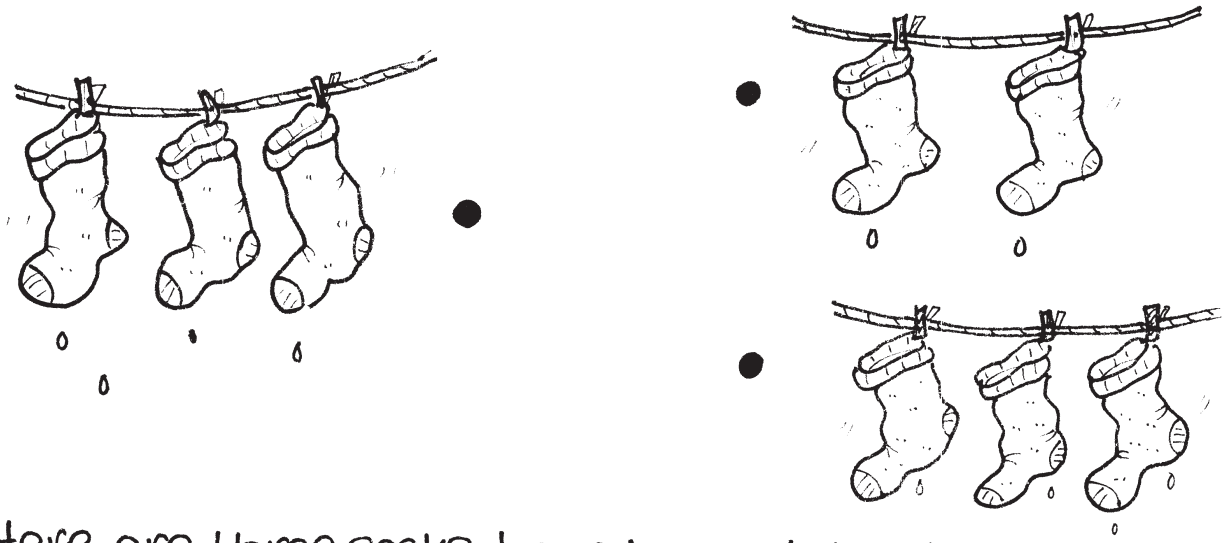

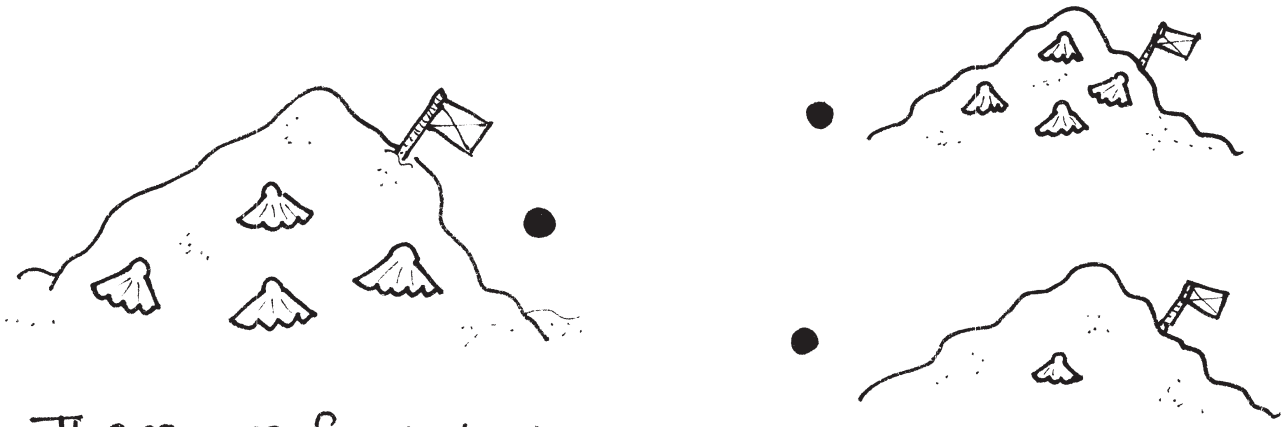

Here are three socks hanging out to dry. Draw a line to the picture that has less than three socks.

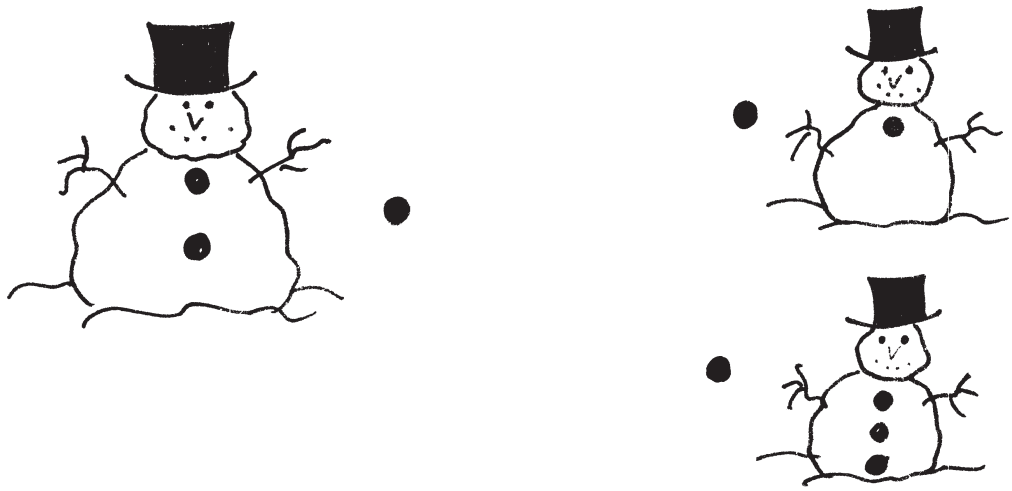

There are four shells on the sandcastle. Draw a line to the sandcastle with less than four shells.

The snowman has two buttons. Draw a line to the snowman with less than two buttons

CIP10, More than/Less than © Helen Rippon, Black Sheep Press 2002. It is permitted for the licensee to photocopy this sheet for use in their clinic/school.
Black Sheep Press, 67, Middleton, Cowling, Keighley, W. Yorks, BD22 0DQ, England Tel; +44(0)1535 631346 Email; alan@blacksheep-epress.com Web; www.blacksheep-epress.com

Licenced to Sure Start, Tower Hamlets PCT

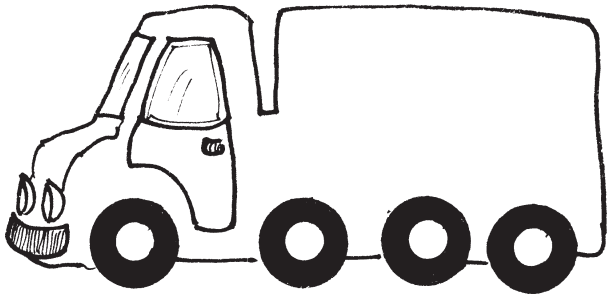

There are four wheels on the truck.

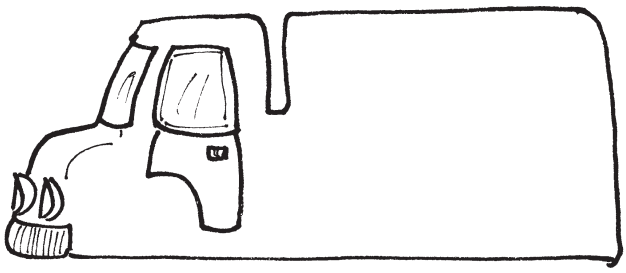

Draw less than four wheels on this truck

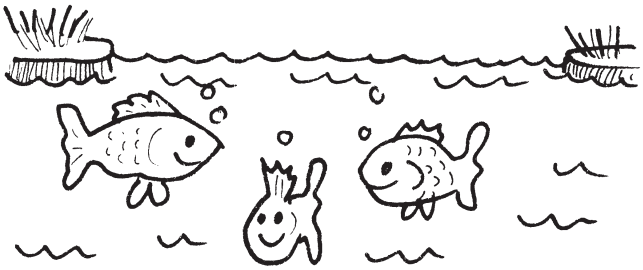

There are three fish in the pond.

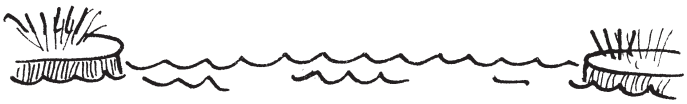

Draw less than three fish in this pond.

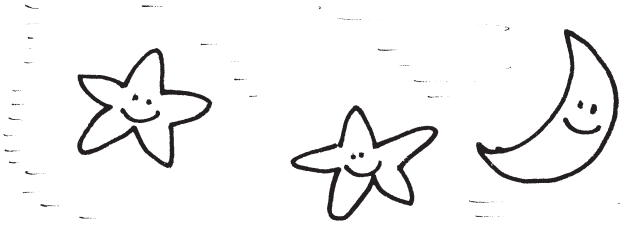

There are two stars in the sky.

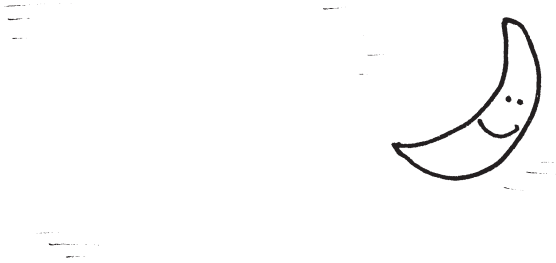

Draw less than two stars here.

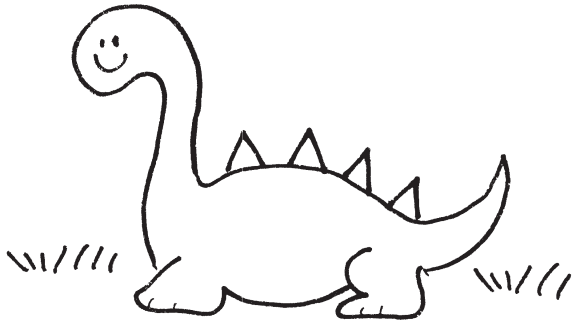

The dinosaur has four spikes on his back

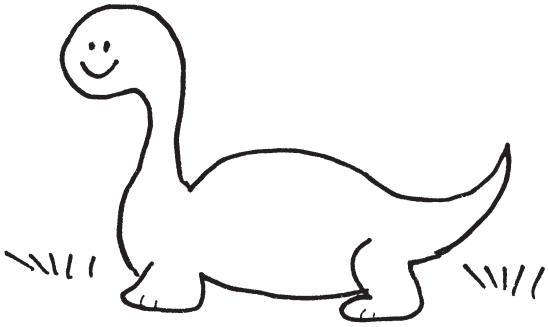

Draw less than four on this dinosaur.

CIP10, More than/Less than © Helen Rippon, Black Sheep Press 2002. It is permitted for the licensee to photocopy this sheet for use in their clinic/school.
Black Sheep Press, 67, Middleton, Cowling, Keighley, W. Yorks, BD22 0DQ, England Tel; +44(0)1535 631346 Email; alan@blacksheep-epress.com Web; www.blacksheep-epress.com

Licenced to Sure Start, Tower Hamlets PCT

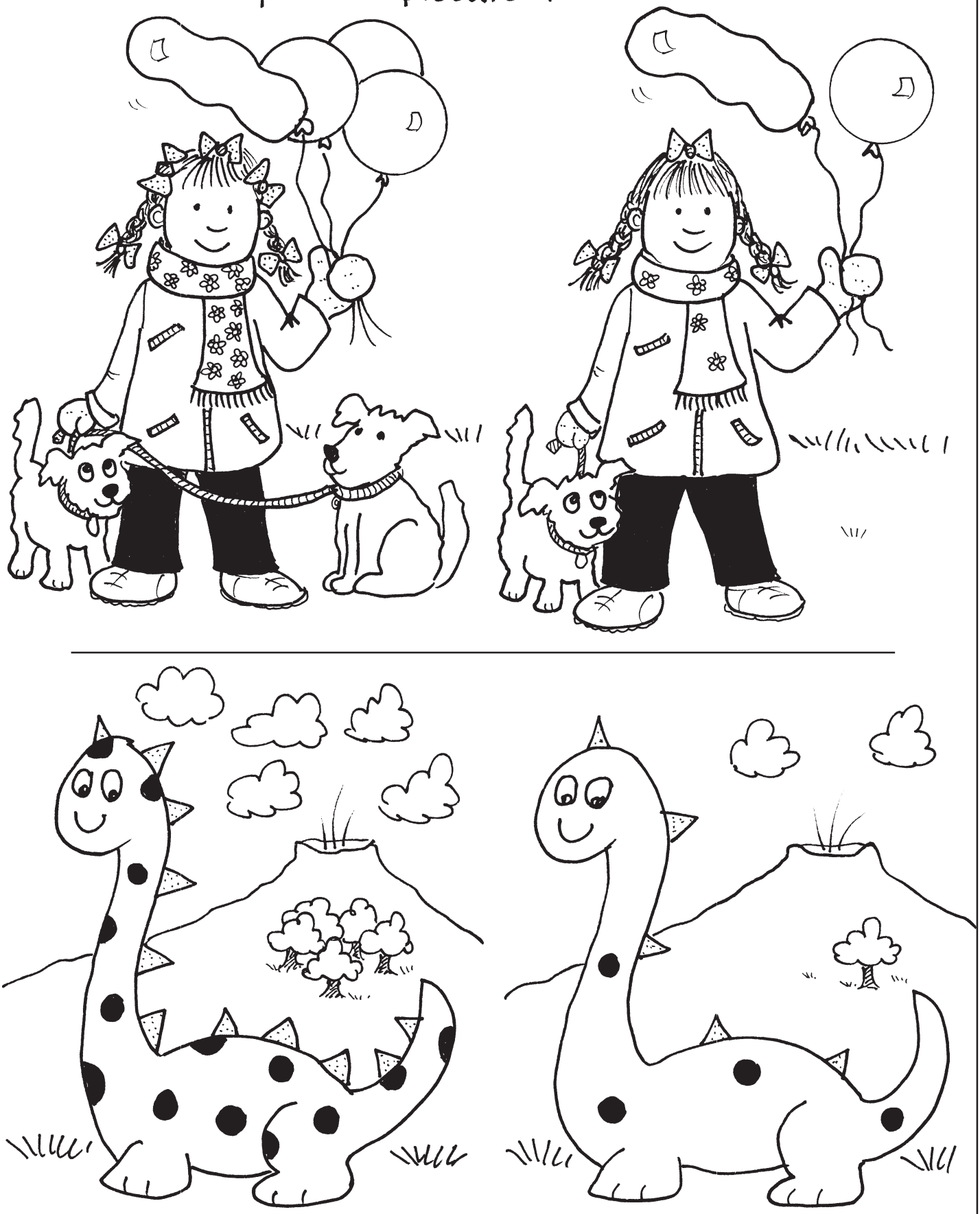

Using the words... LESS THAN... spot 4 differences between each pair of pictures.

CIP10, More than/Less than © Helen Rippon, Black Sheep Press 2002. It is permitted for the licensee to photocopy this sheet for use in their clinic/school.
Black Sheep Press, 67, Middleton, Cowling, Keighley, W. Yorks, BD22 0DQ, England Tel; +44(0)1535 631346 Email; alan@blacksheep-epress.com Web; www.blacksheep-epress.com

Licenced to Sure Start, Tower Hamlets PCT

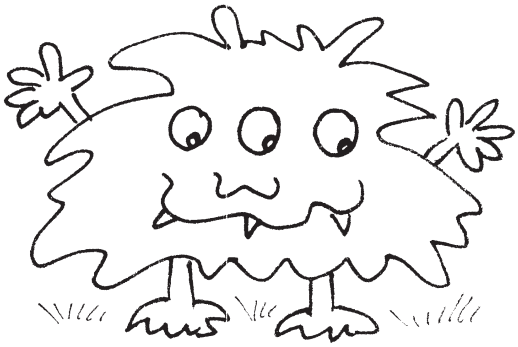

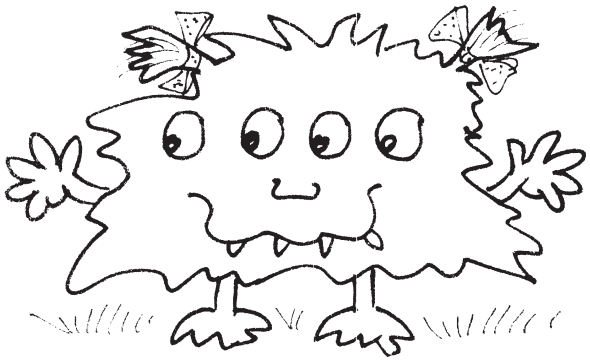

Answer the questions... then colour in the pictures

Micky Monster has 3 eyes!... How many eyes does Mandy Monster have?

Does Mandy have <u>more</u> than Micky? .... ..or <u>less</u> than Micky? How many more?

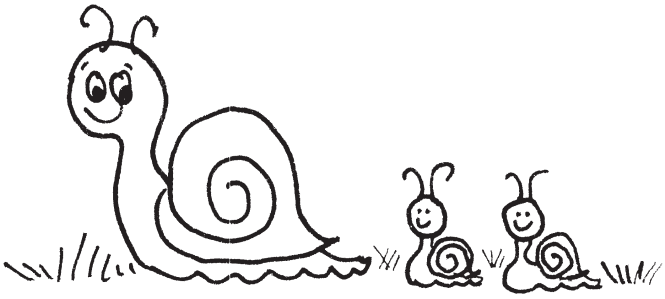

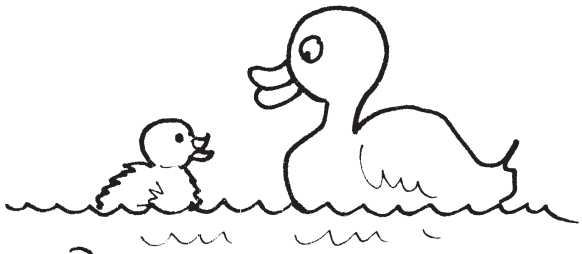

Using the same question format, talk about the pairs of pictures on this page..and the next.

How many babies?

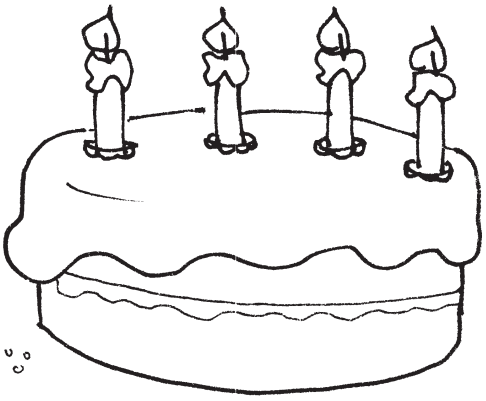

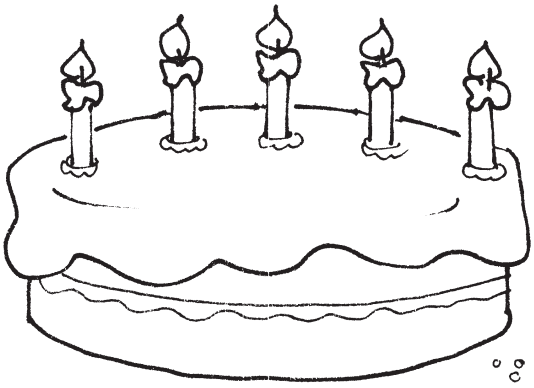

How many candles?

Black Sheep Press, 67, Middleton, Cowling, Keighley, W. Yorks, BD22 0DQ, England Tel; +44(0)1535 631346 Email; alan@blacksheep-epress.com Web; www.blacksheep-epress.com

Licenced to Sure Start, Tower Hamlets PCT

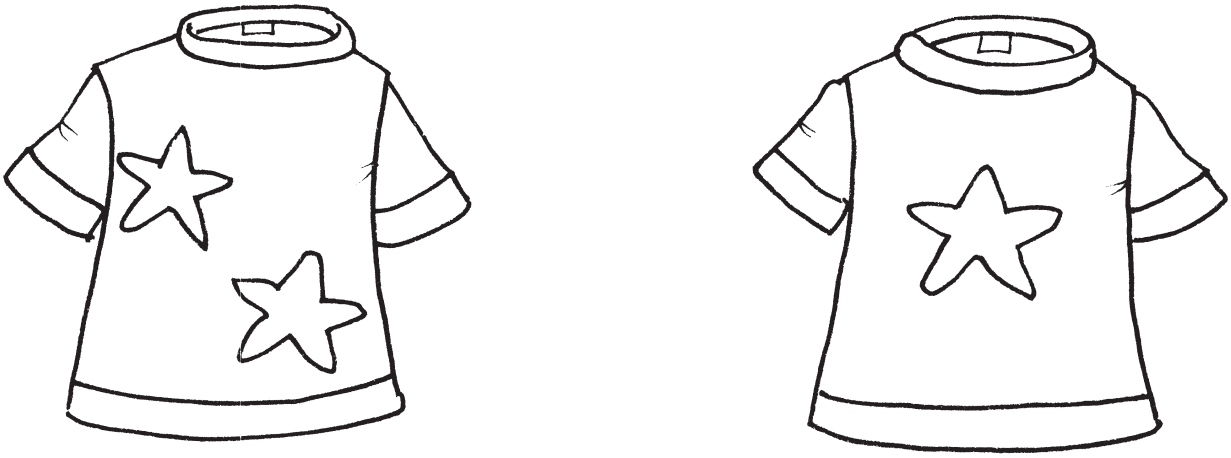

How many stars ?

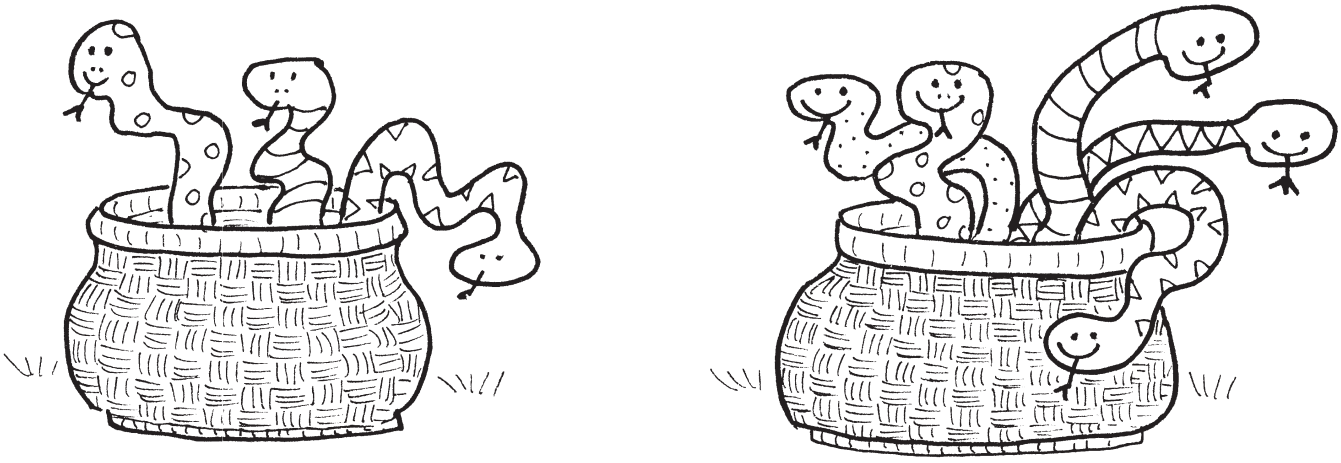

How many snakes ?

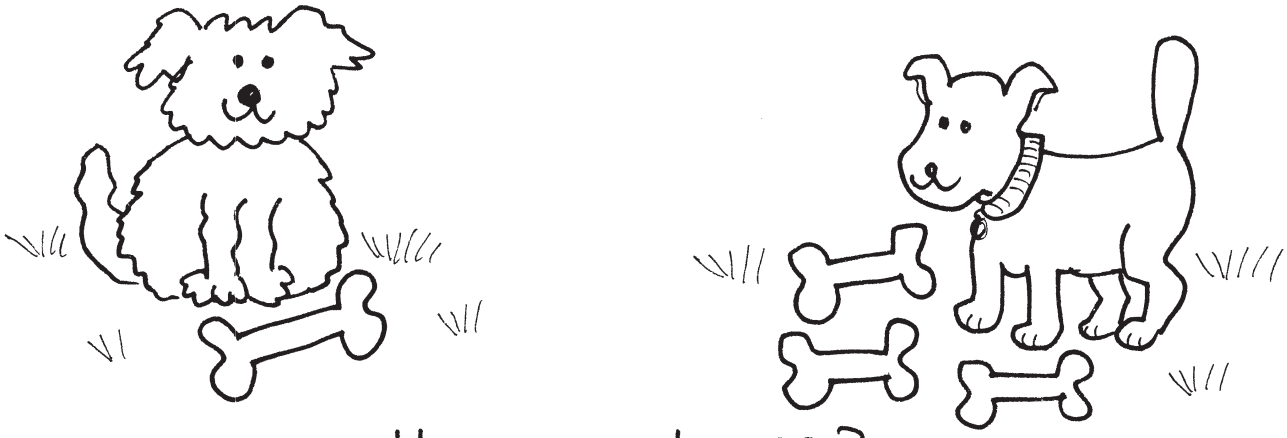

How many bones ?

☆ Do you have more pencils .. or less pencils than the person sitting next to you ?

CIP10, More than/Less than © Helen Rippon, Black Sheep Press 2002. It is permitted for the licensee to photocopy this sheet for use in their clinic/school.
Black Sheep Press, 67, Middleton, Cowling, Keighley, W. Yorks, BD22 0DQ, England Tel; +44(0)1535 631346 Email; alan@blacksheep-epress.com Web; www.blacksheep-epress.com

Licenced to Sure Start, Tower Hamlets PCT

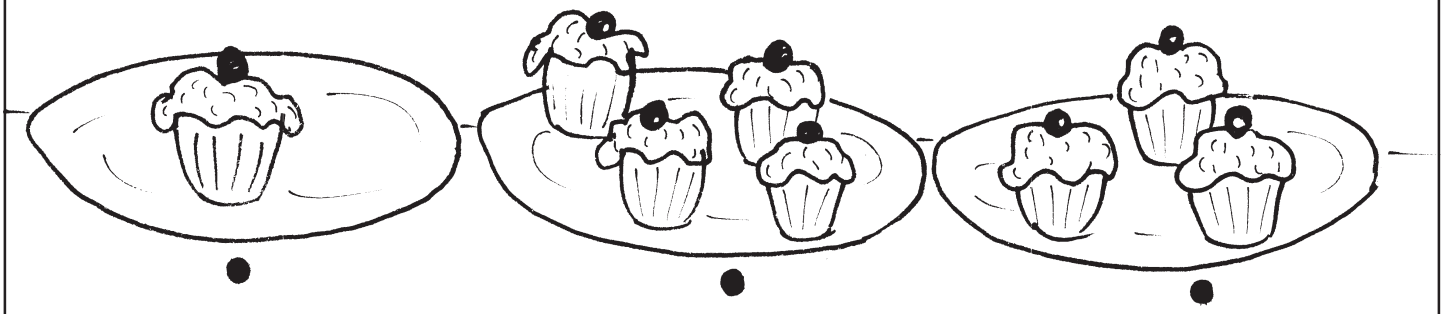

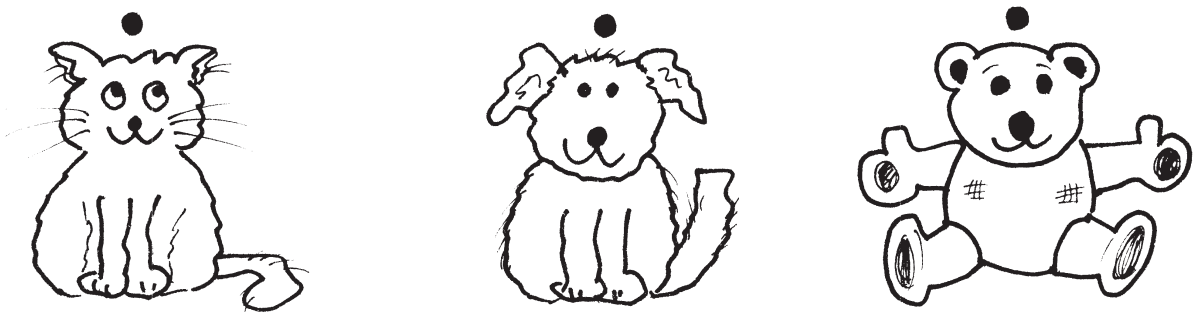

Cat says… " I have 3 cakes on my plate".
Draw a line between Cat and her plate.

Dog says… " I have LESS than that".
Draw a line between Dog and his plate.

Cat says… " I have 3 cakes"… but …
Ted says… " I have more than that".
Draw a line between Ted and his plate

Who has LESS cakes than Ted?
(Draw a circle around them.)

Who has more cakes than Dog?
(Draw a circle around them.)

CIP10, More than/Less than © Helen Rippon, Black Sheep Press 2002. It is permitted for the licensee to photocopy this sheet for use in their clinic/school.
Black Sheep Press, 67, Middleton, Cowling, Keighley, W. Yorks, BD22 0DQ, England Tel; +44(0)1535 631346 Email; alan@blacksheep-epress.com Web; www.blacksheep-epress.com

Licenced to Sure Start, Tower Hamlets PCT

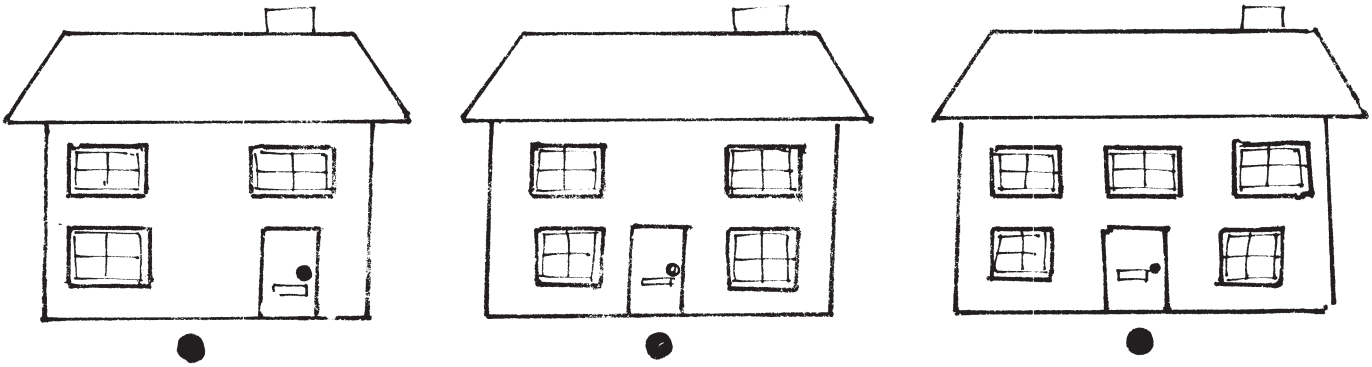

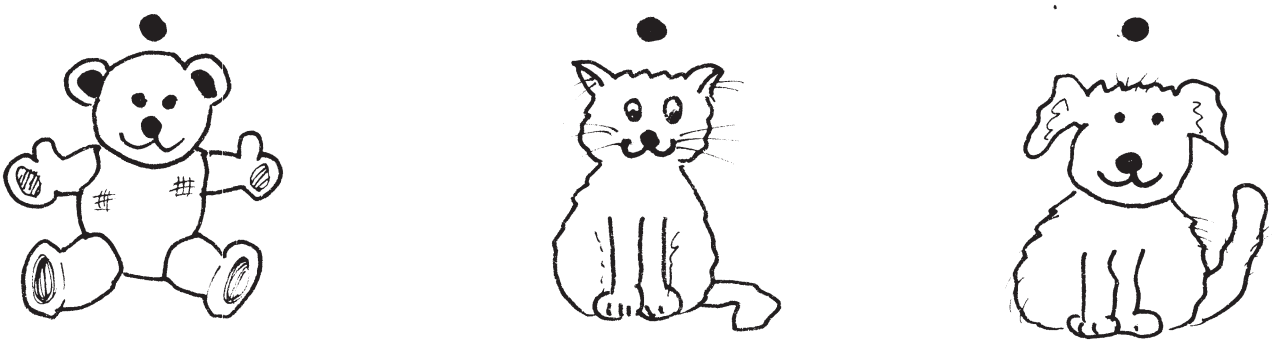

Ted says… " My house has 4 windows ".
Draw a line between Ted and his house.

Cat says… " I have more windows than you "
Draw a line between Cat and her house.

Ted says… " I have 4 windows… but…
Dog says… " I have less windows than you "
Draw a line between Dog and his house.

Who has MORE windows than Dog?
(Draw a circle around them)

Who has LESS windows than Cat?
(Draw a circle around them)

CIP10, More than/Less than © Helen Rippon, Black Sheep Press 2002. It is permitted for the licensee to photocopy this sheet for use in their clinic/school.
Black Sheep Press, 67, Middleton, Cowling, Keighley, W. Yorks, BD22 0DQ, England Tel; +44(0)1535 631346 Email; alan@blacksheep-epress.com Web; www.blacksheep-epress.com

Licenced to Sure Start, Tower Hamlets PCT

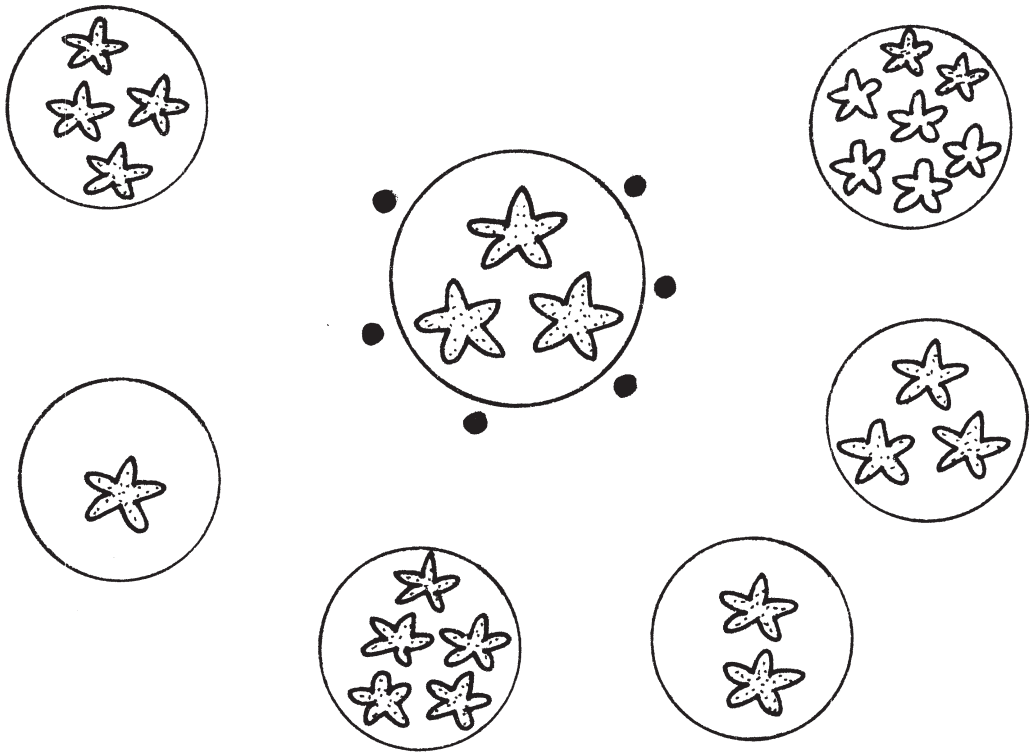

Count the stars in the middle circle. Draw lines to all the little circles that have MORE stars in them.

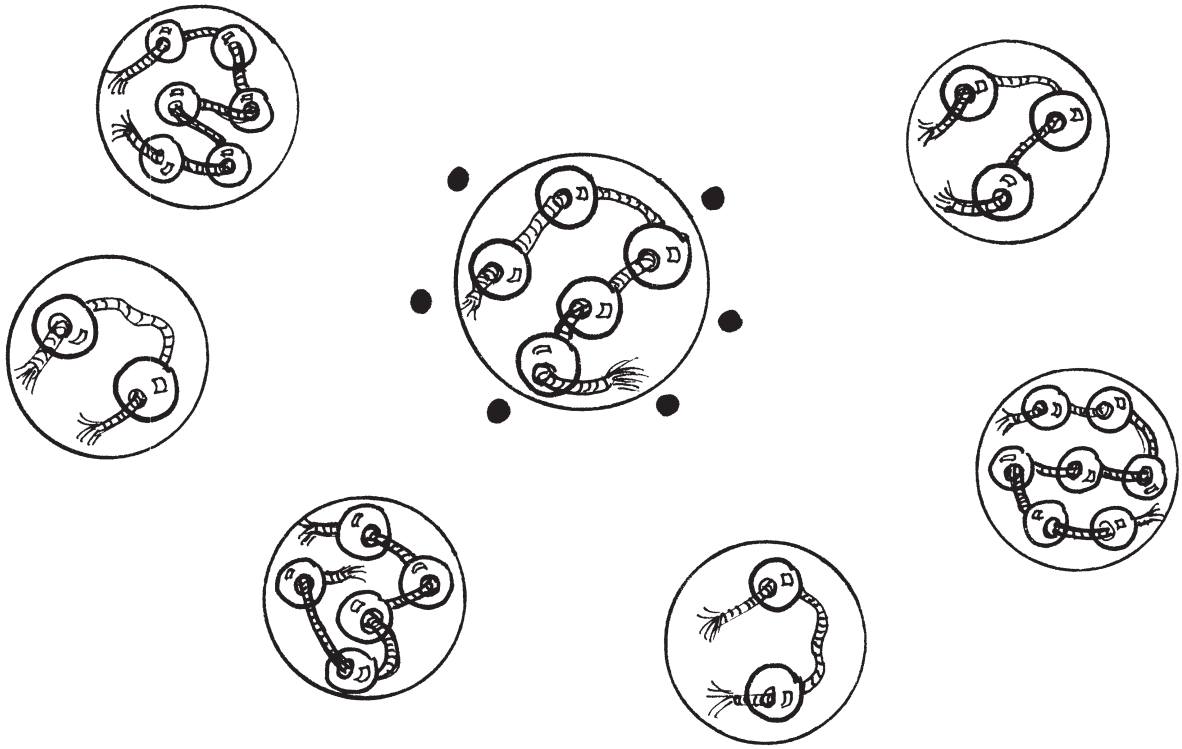

Count the beads in the middle circle. Draw lines to all the little circles that have LESS beads in them

CIP10, More than/Less than © Helen Rippon, Black Sheep Press 2002. It is permitted for the licensee to photocopy this sheet for use in their clinic/school.
Black Sheep Press, 67, Middleton, Cowling, Keighley, W. Yorks, BD22 0DQ, England Tel; +44(0)1535 631346 Email; alan@blacksheep-epress.com Web; www.blacksheep-epress.com

Licenced to Sure Start, Tower Hamlets PCT

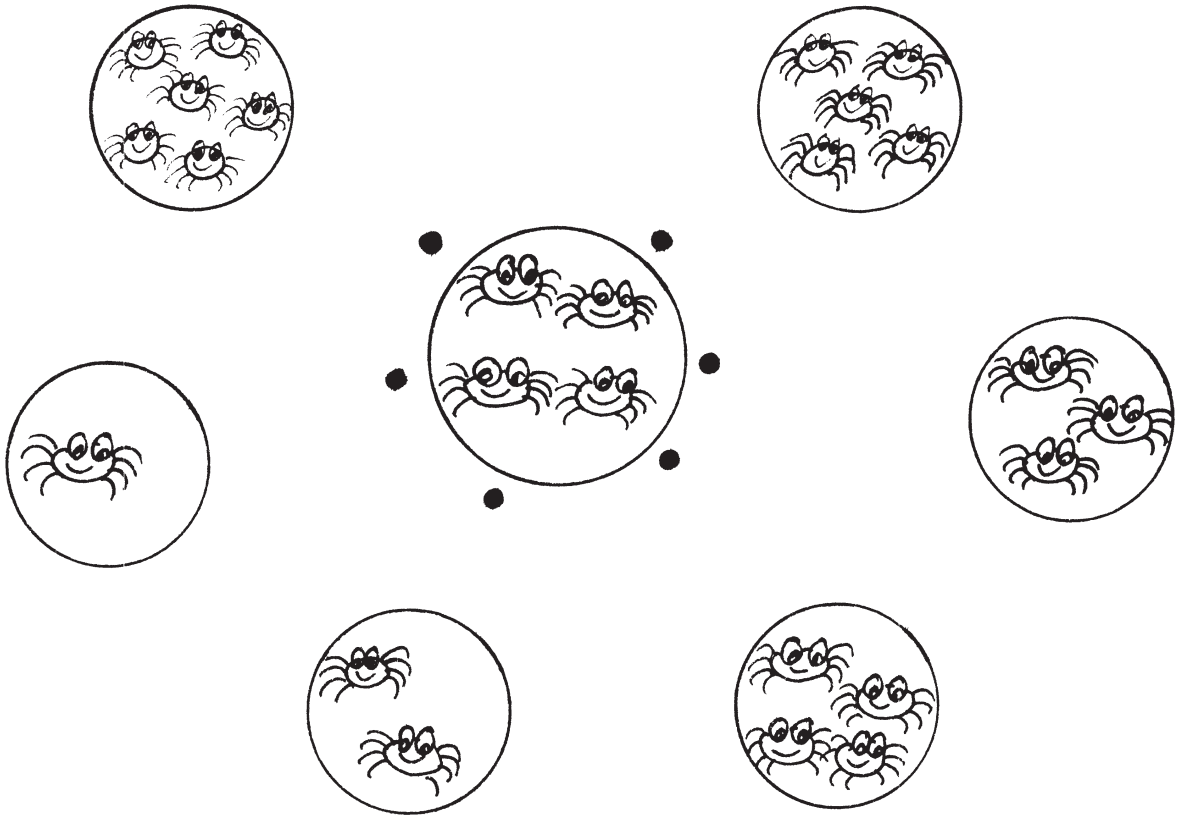

Count the spiders in the middle circle. Draw lines to all the little circles that have LESS spiders in them

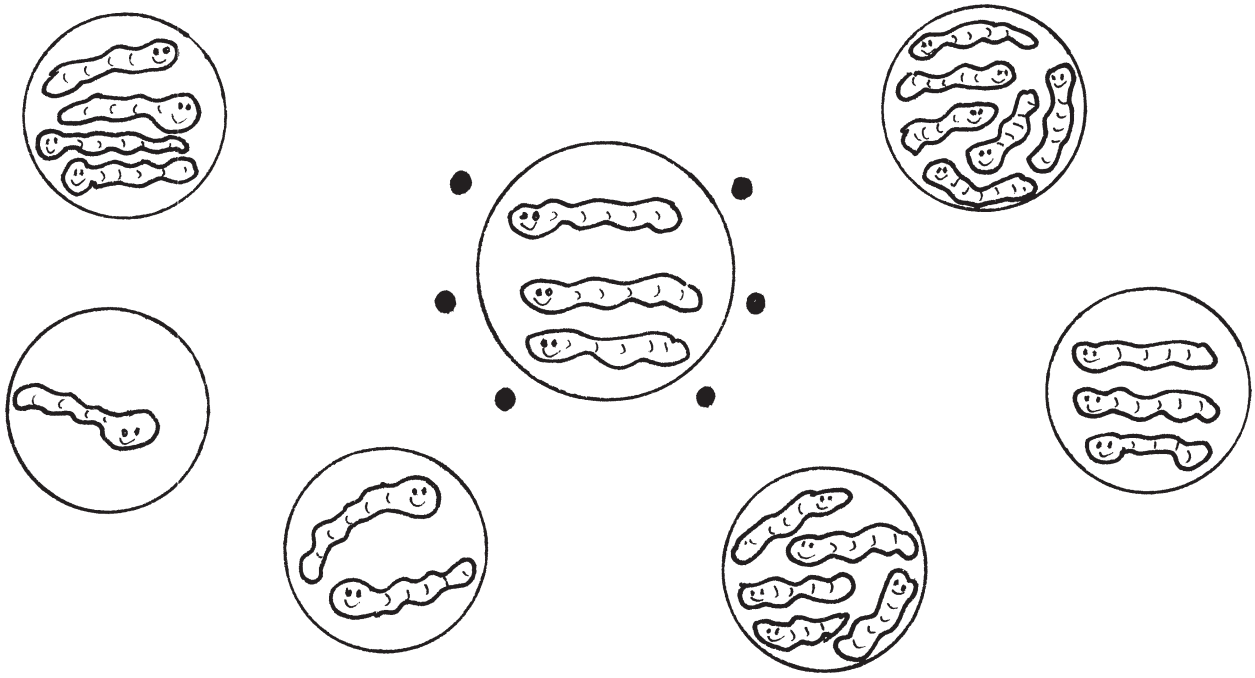

Count the worms in the middle circle. Draw lines to all the little circles that have MORE worms in them.

CIP10, More than/Less than © Helen Rippon, Black Sheep Press 2002. It is permitted for the licensee to photocopy this sheet for use in their clinic/school.
Black Sheep Press, 67, Middleton, Cowling, Keighley, W. Yorks, BD22 0DQ, England Tel; +44(0)1535 631346 Email; alan@blacksheep-epress.com Web; www.blacksheep-epress.com

Licenced to Sure Start, Tower Hamlets PCT